Name:_____

How Many Bones?

Directions: Look at each of the fish from the story The Salmon and the Eel and determine how many bones are in each fish.

1.

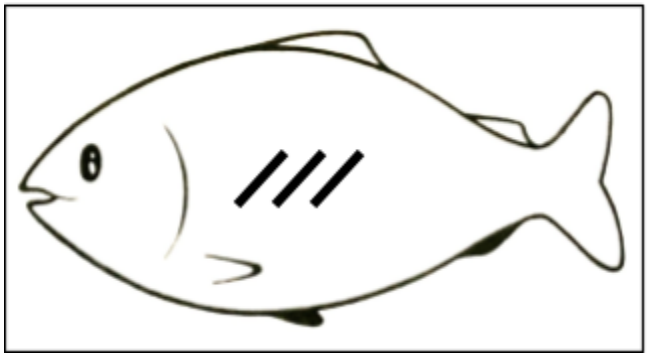

How many bones: _____

2.

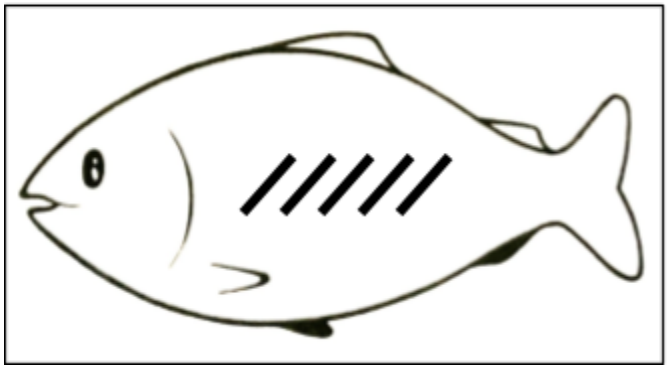

How many bones: _____

3.

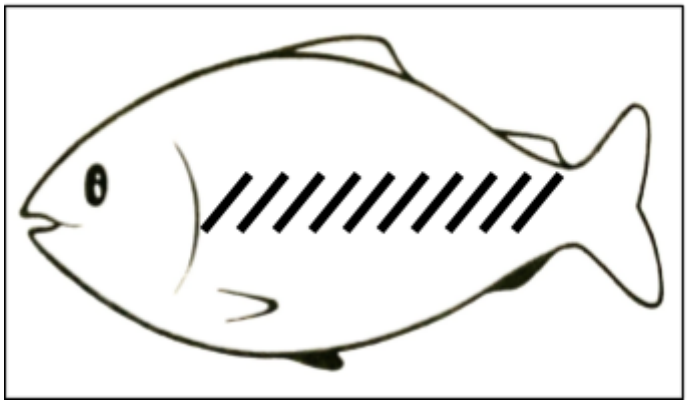

How many bones: _____

4.

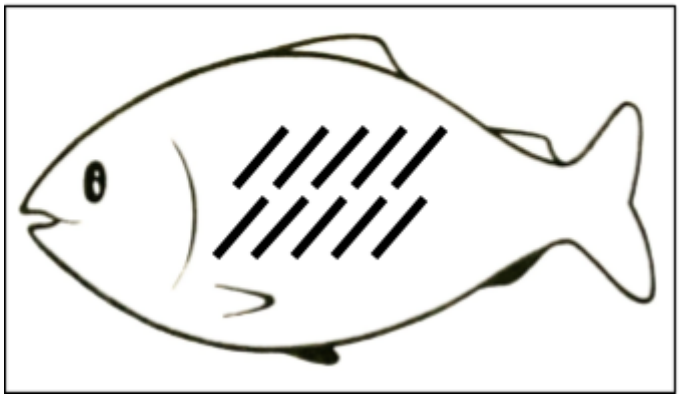

How many bones: _____

5.

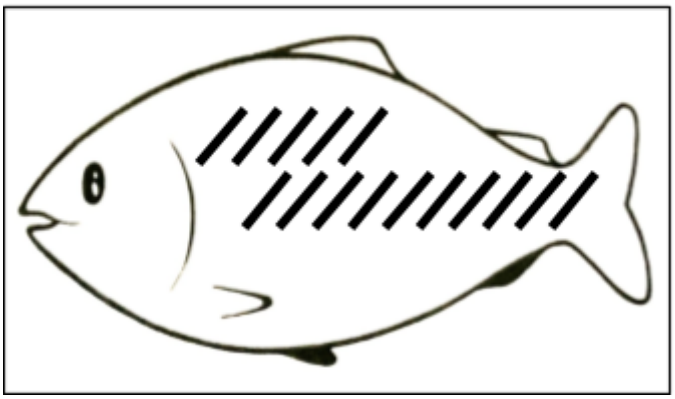

How many bones: _____